The Very Hungry Caterpillar Addition

Write the answers in the circles. Then write the number sentence on the line below.

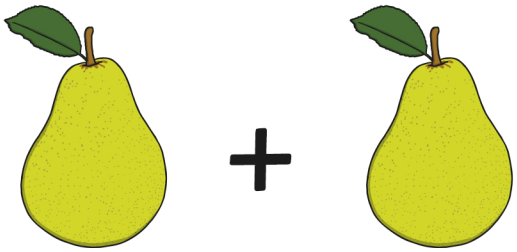

\+ = ○

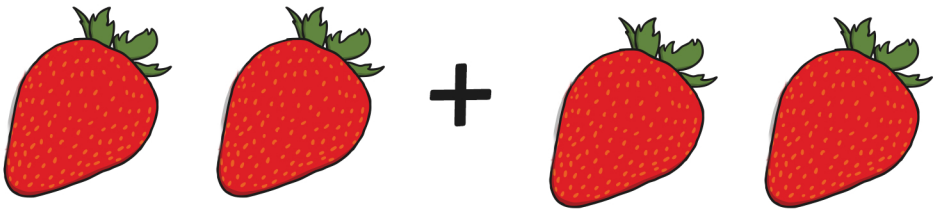

\+ = ○

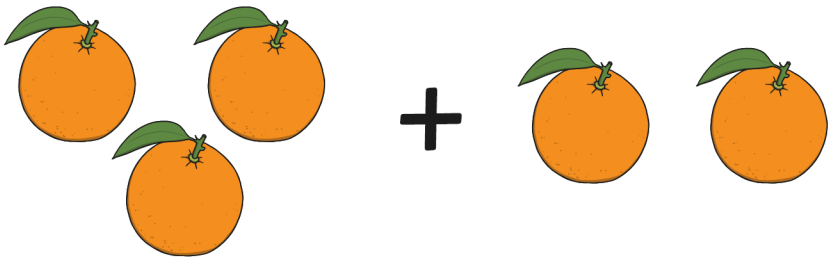

\+ = ○

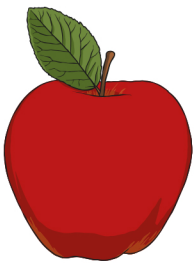

\+ = ○

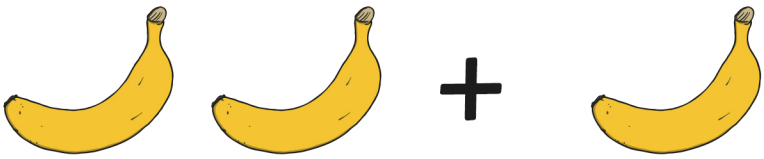

\+ = ○

The Very Hungry Caterpillar Addition

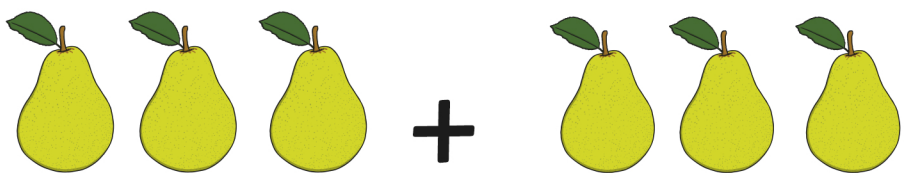

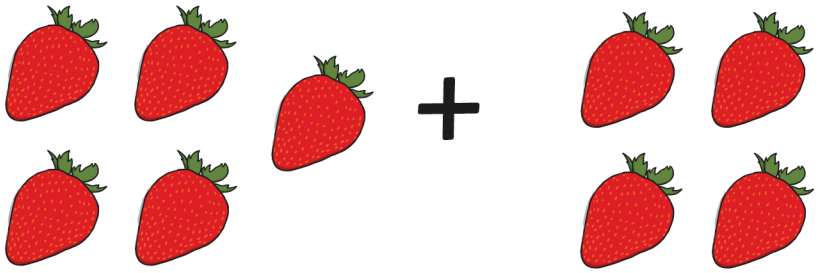

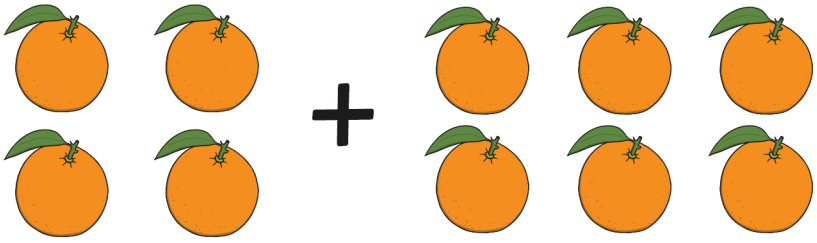

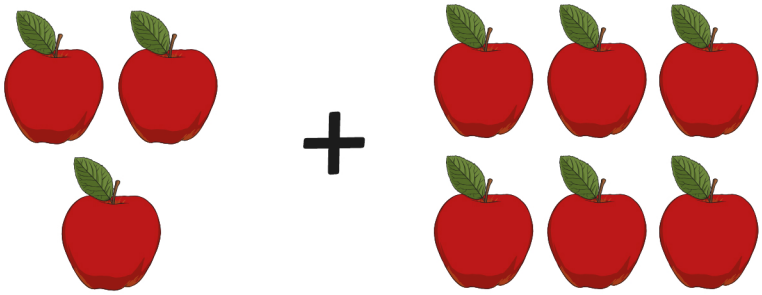

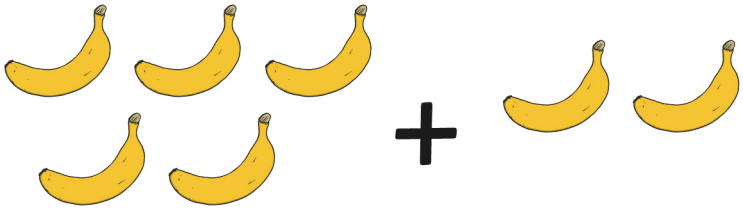

Write the answers in the circles. Then write the number sentence on the line below.

The Very Hungry Caterpillar Addition

Write the answers in the circles. Then write the number sentence on the line below.

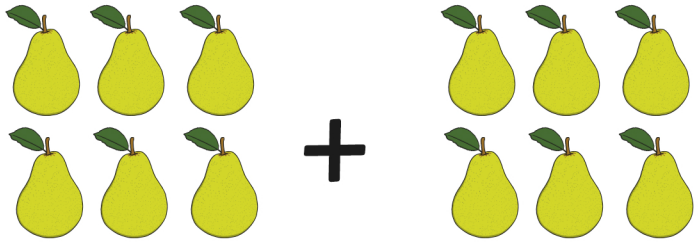

\+ = ◯

_____

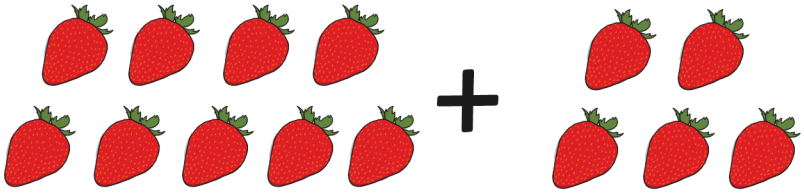

\+ = ◯

_____

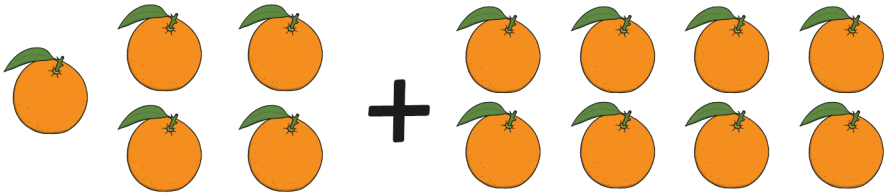

\+ = ◯

_____

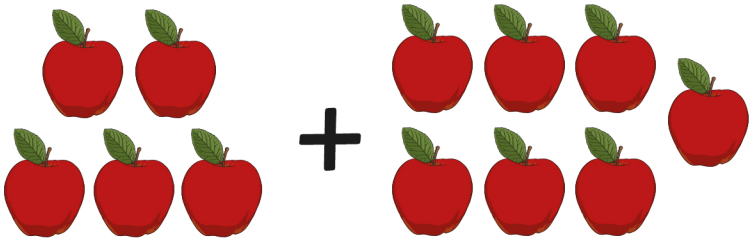

\+ = ◯

_____

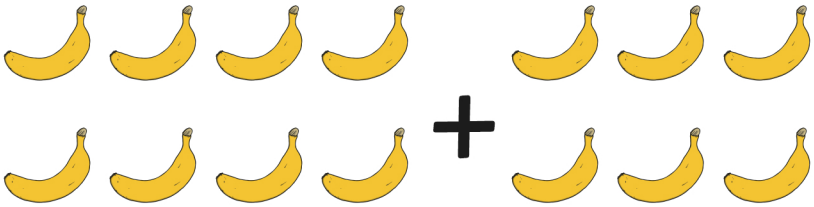

\+ = ◯

_____